Use the lab sheet, draw the picture and name the feature.

#1

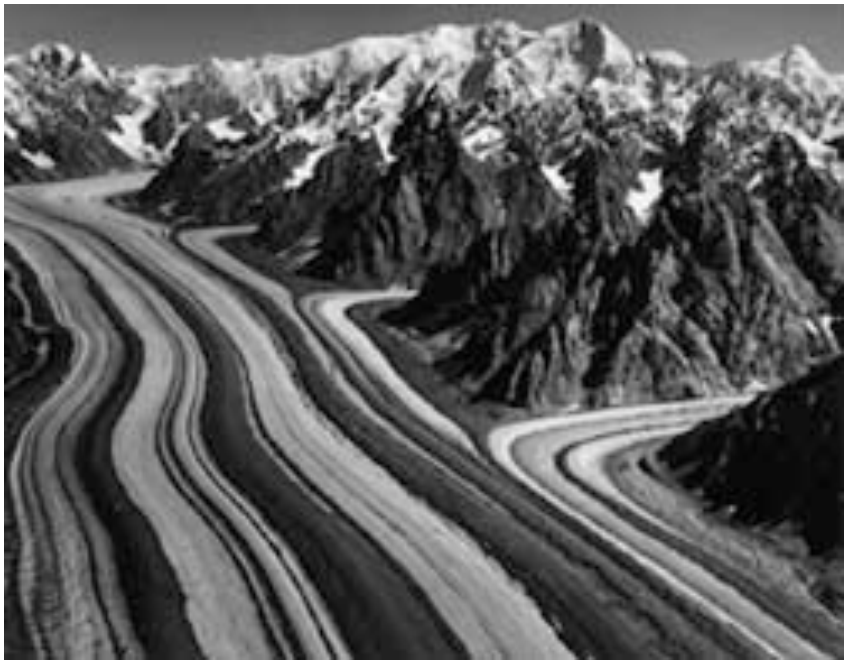

#3

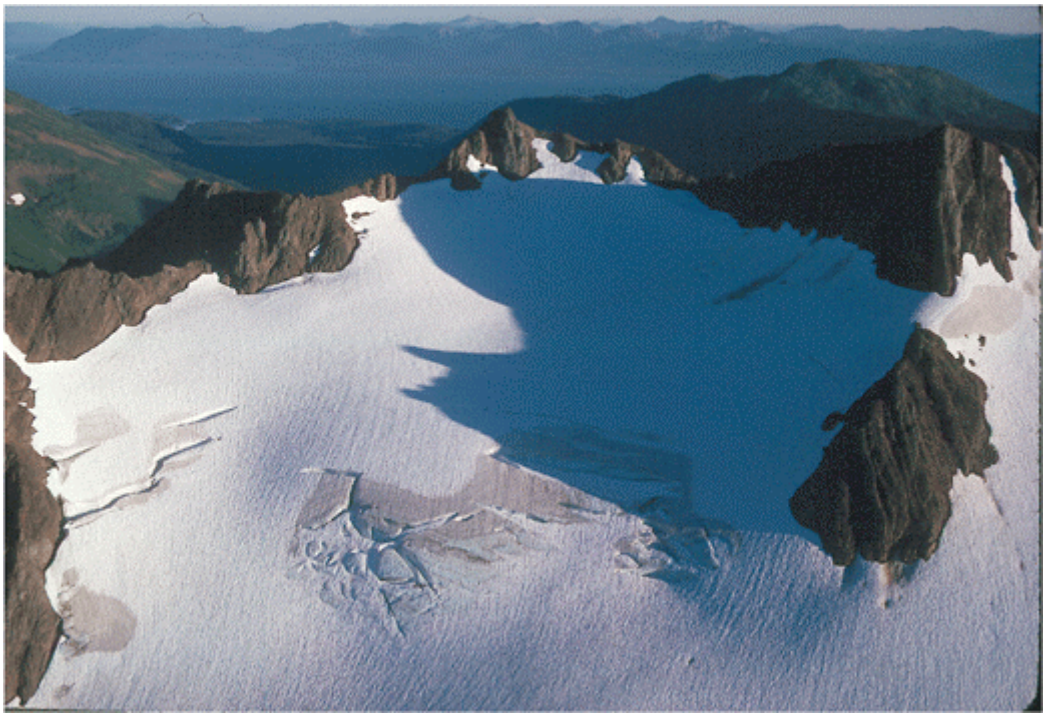

#2

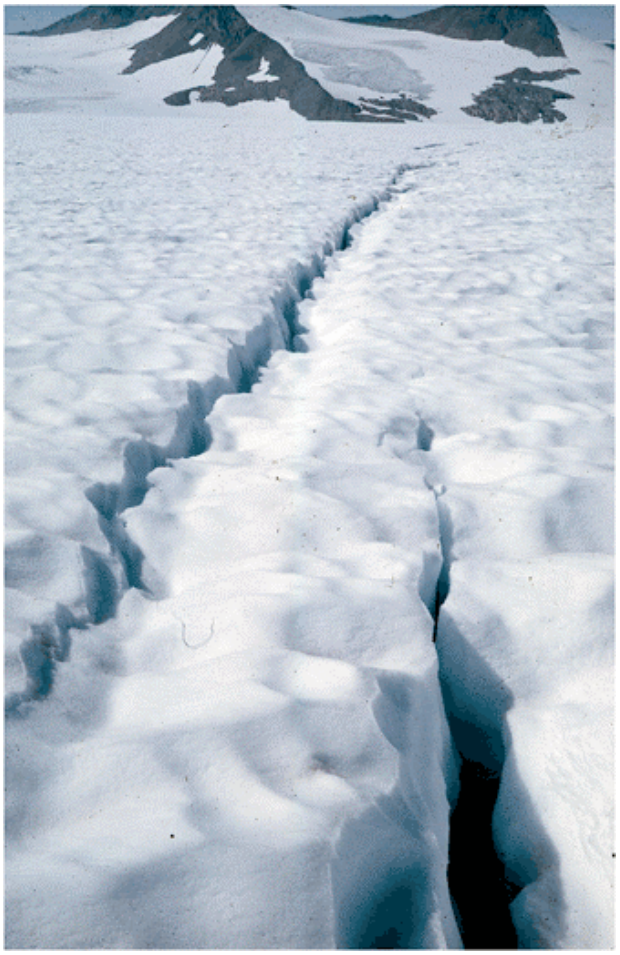

#4

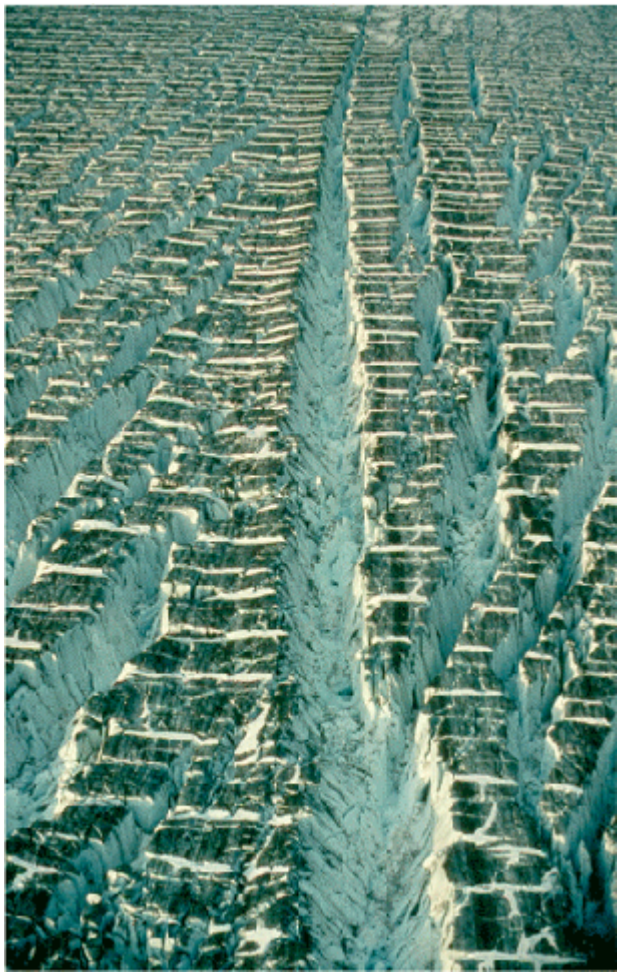

#5

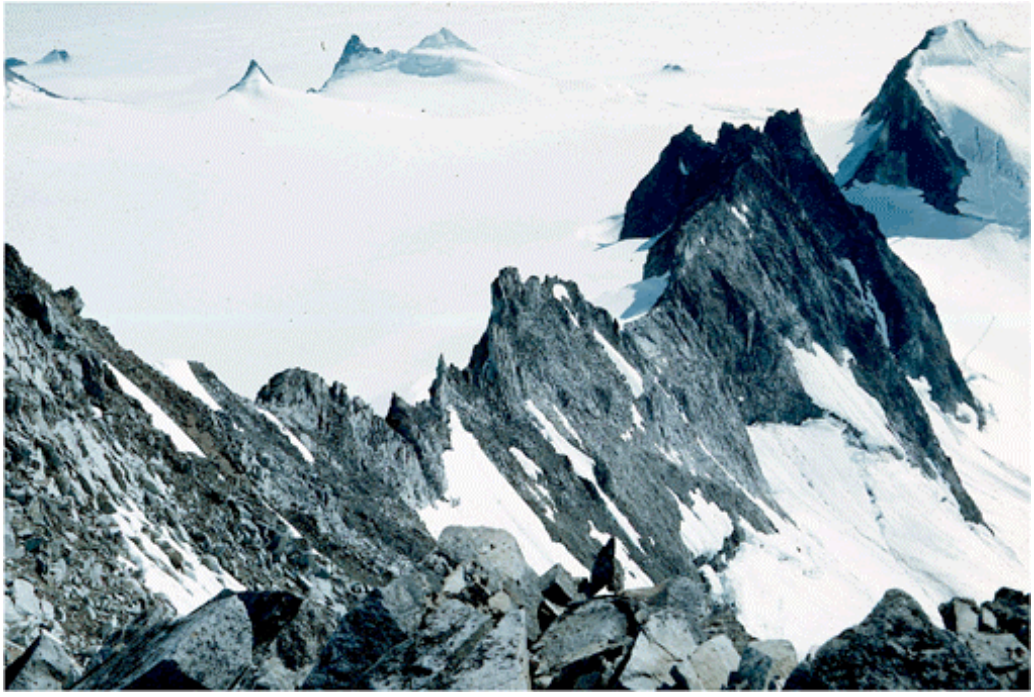

#7

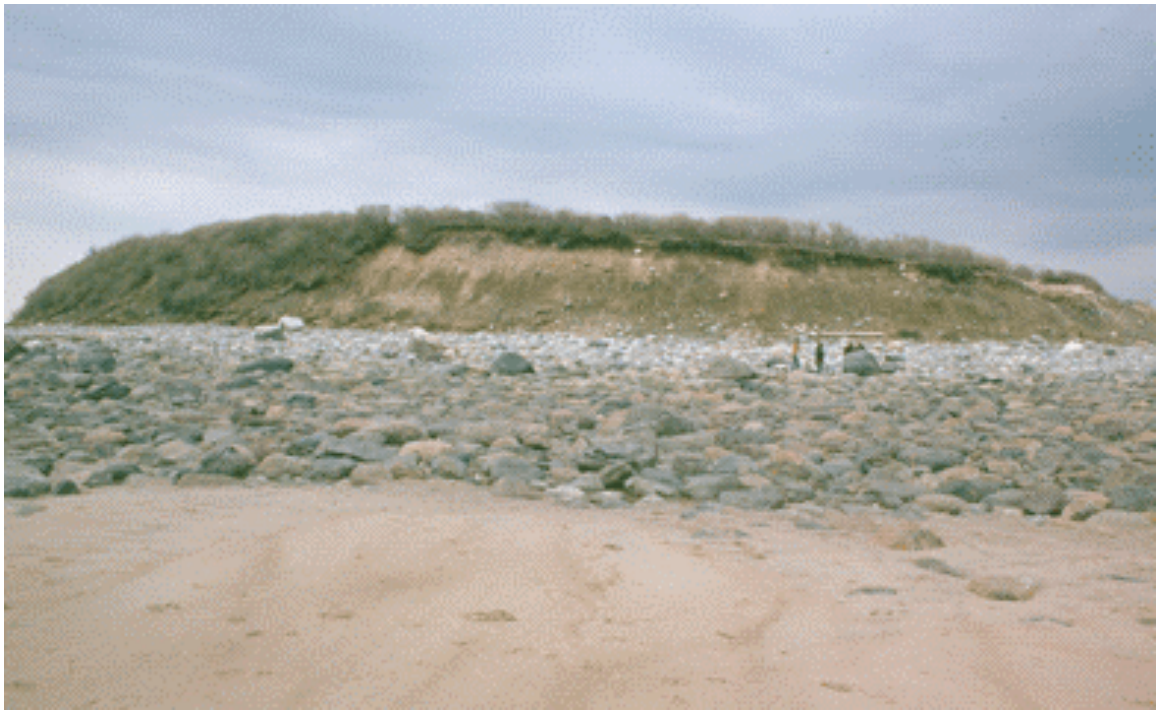

#6

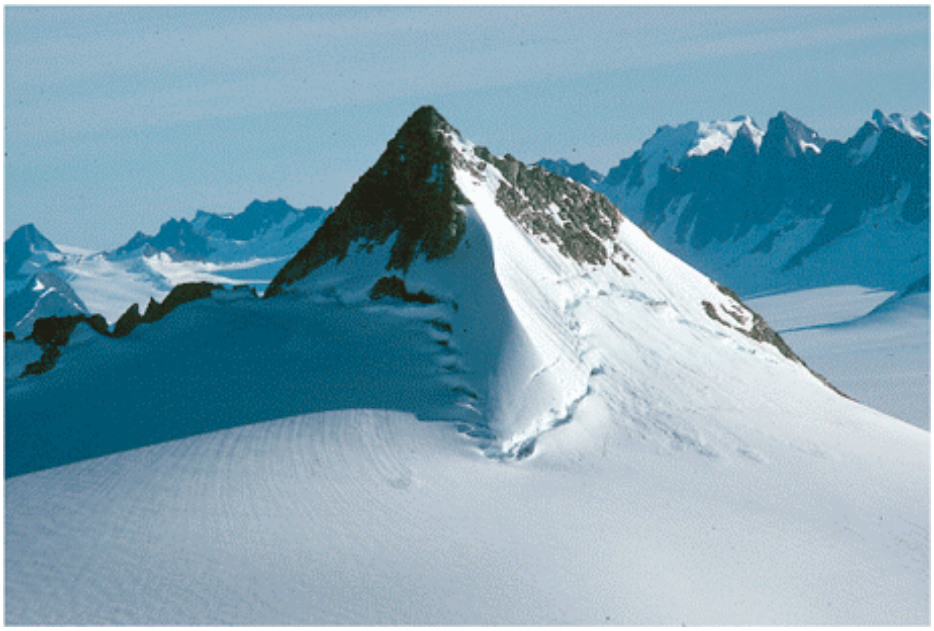

#8

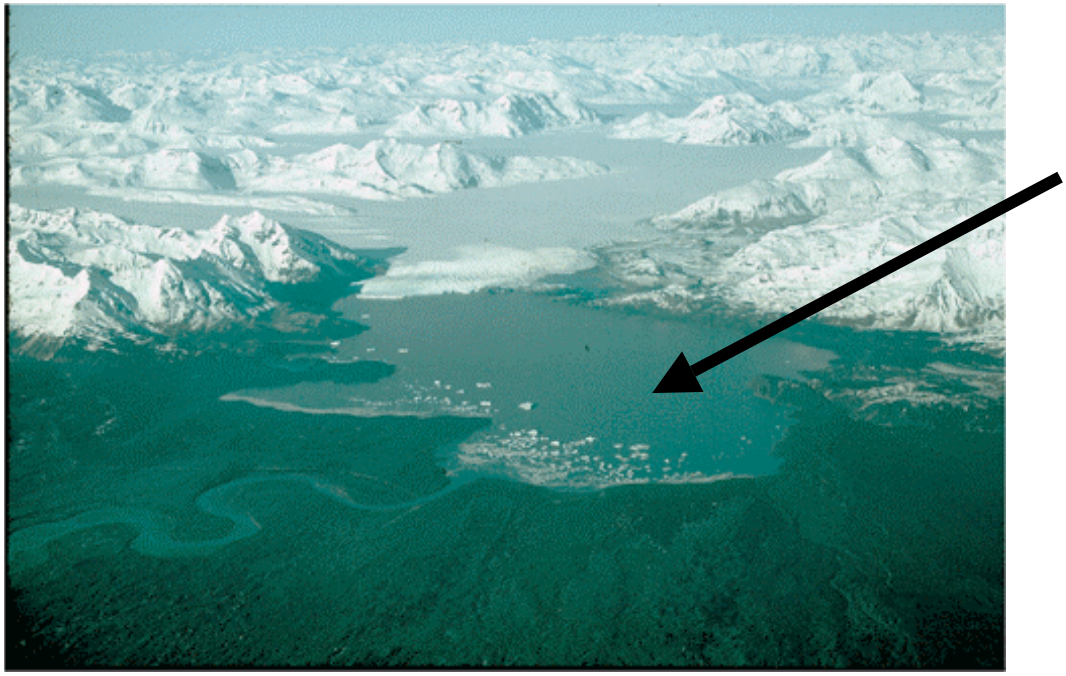

#9

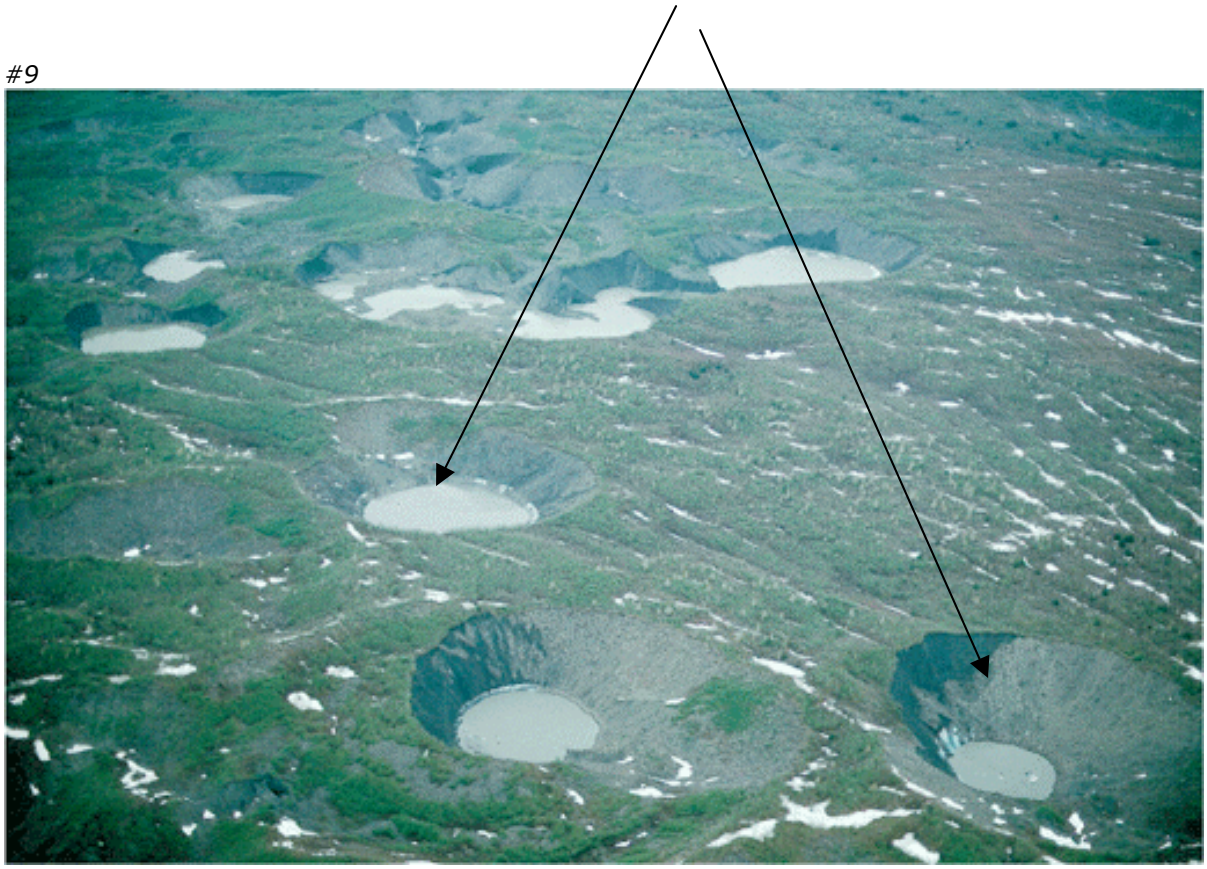

#10 (2 answers)

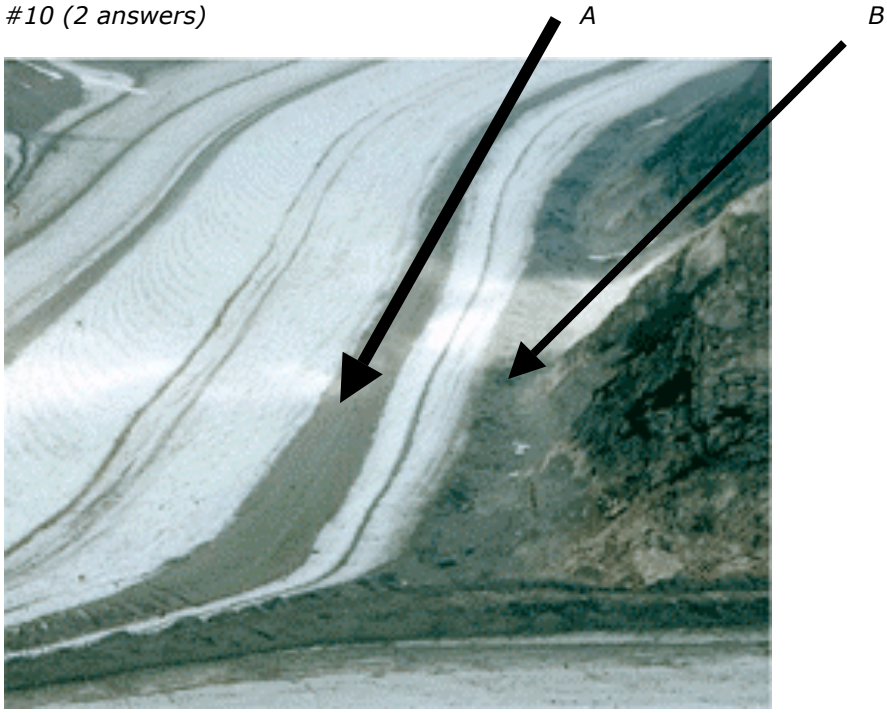

#11

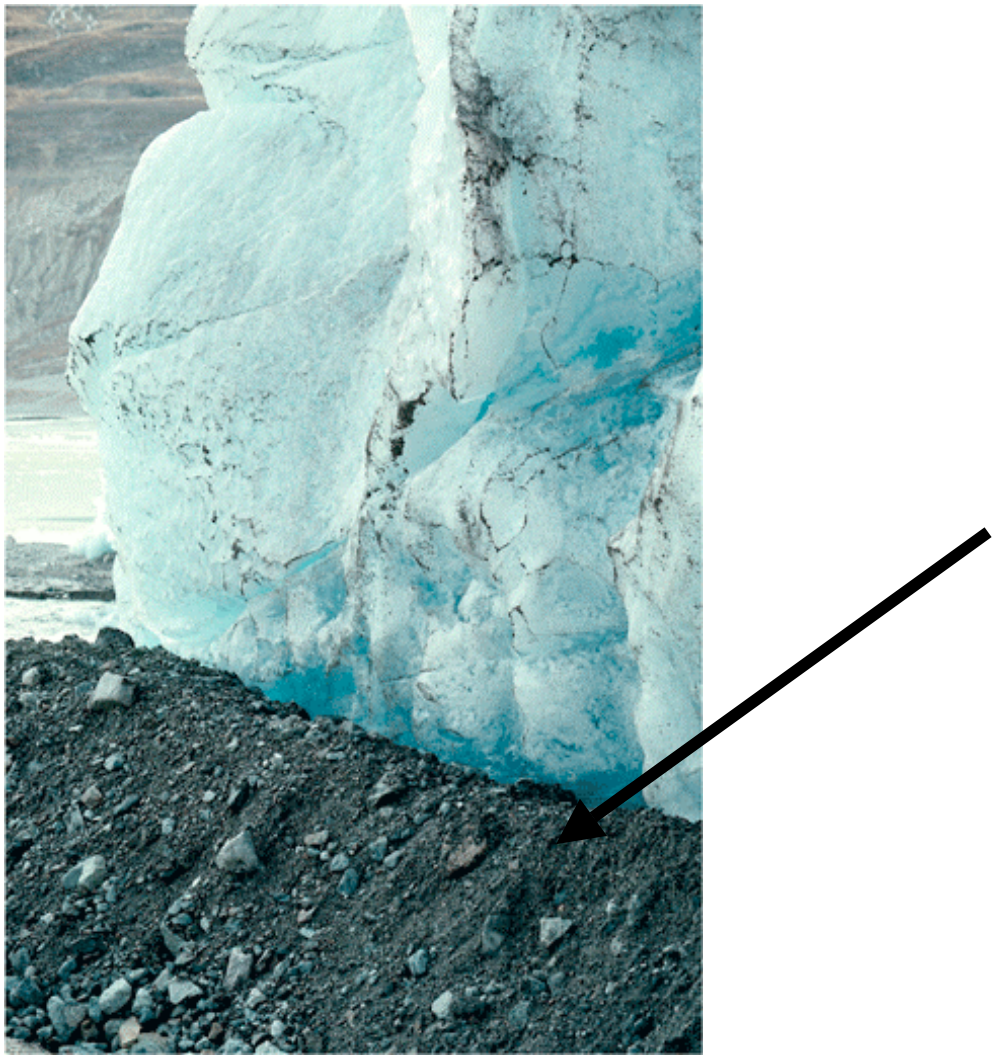

#12 (two answers)

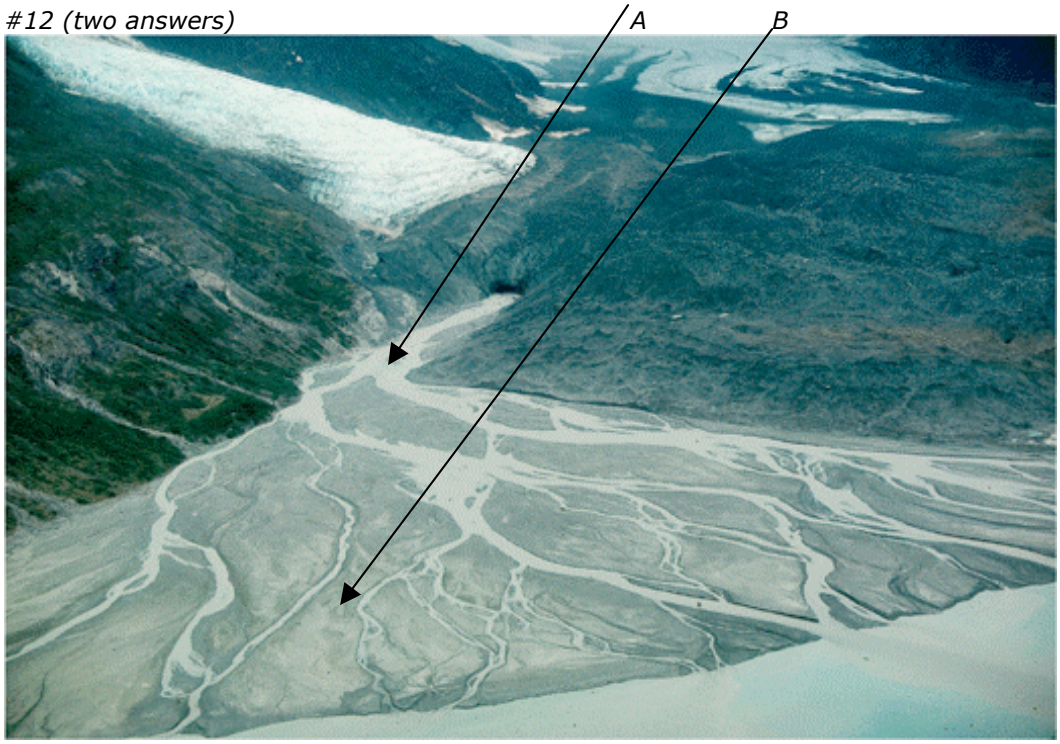

#13

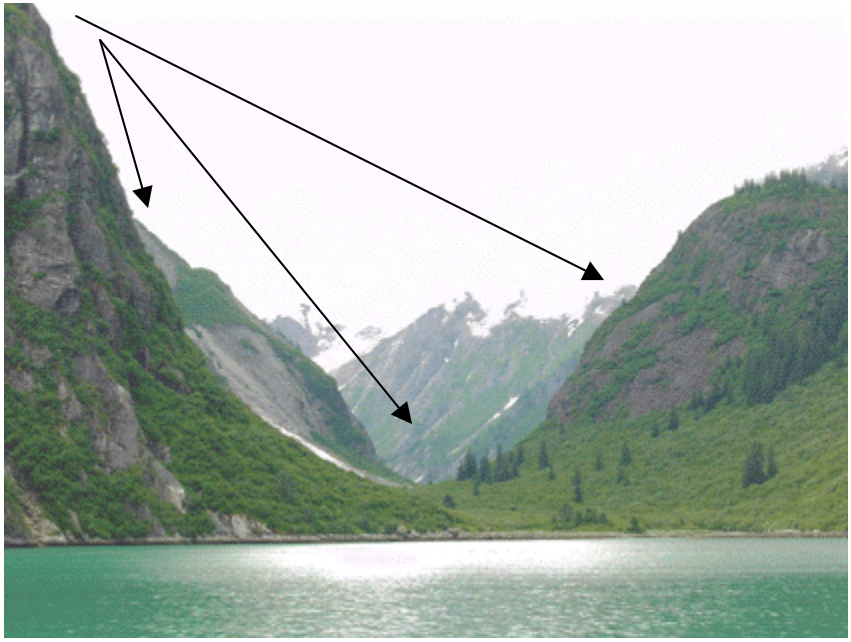

#14

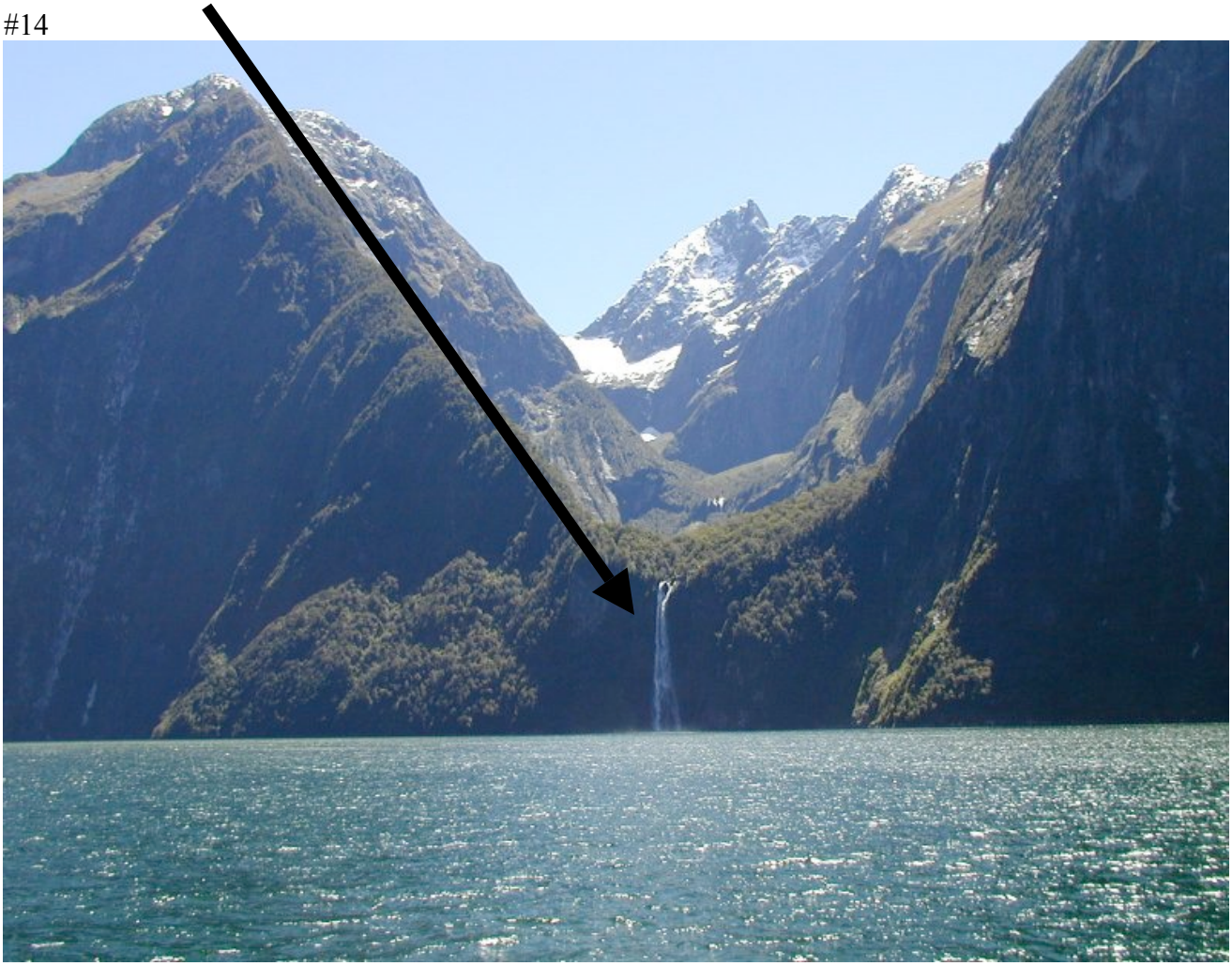